VERY SHORT ANSWER:

I. Choose the best answers:

1. 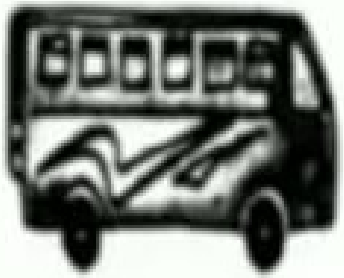 This is _____ view of a bus (side/front)

2. 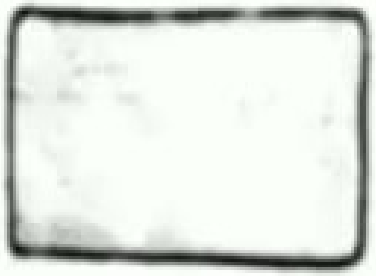 This is _____ view of a table (top/back)

www.BANDICAM.com

3. 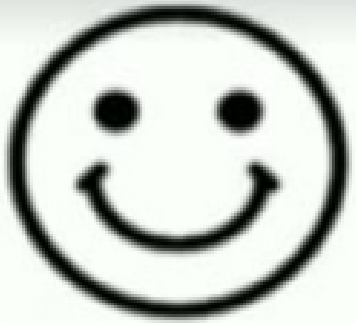 This is _____ view of a face (front/side)

4. 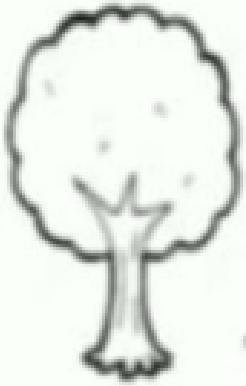 This is _____ view of tree (front/side)

5. 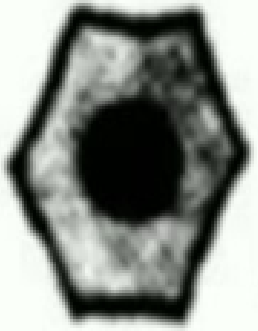 This is _____ view of a pencil (back/side)

www.BANDICAM.com

6. 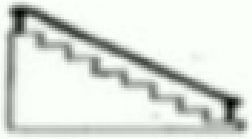 This is _____ view of stairs (front/side)

7. 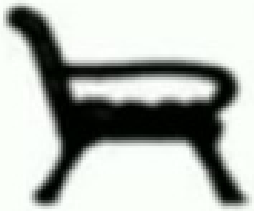 This is _____ view of a chair (back/side)

SHORT ANSWER:

1.What are the four different types of view.

2. Circle the letters which have symmetry.

A P C F H J

www.BANDICAM.com

3.

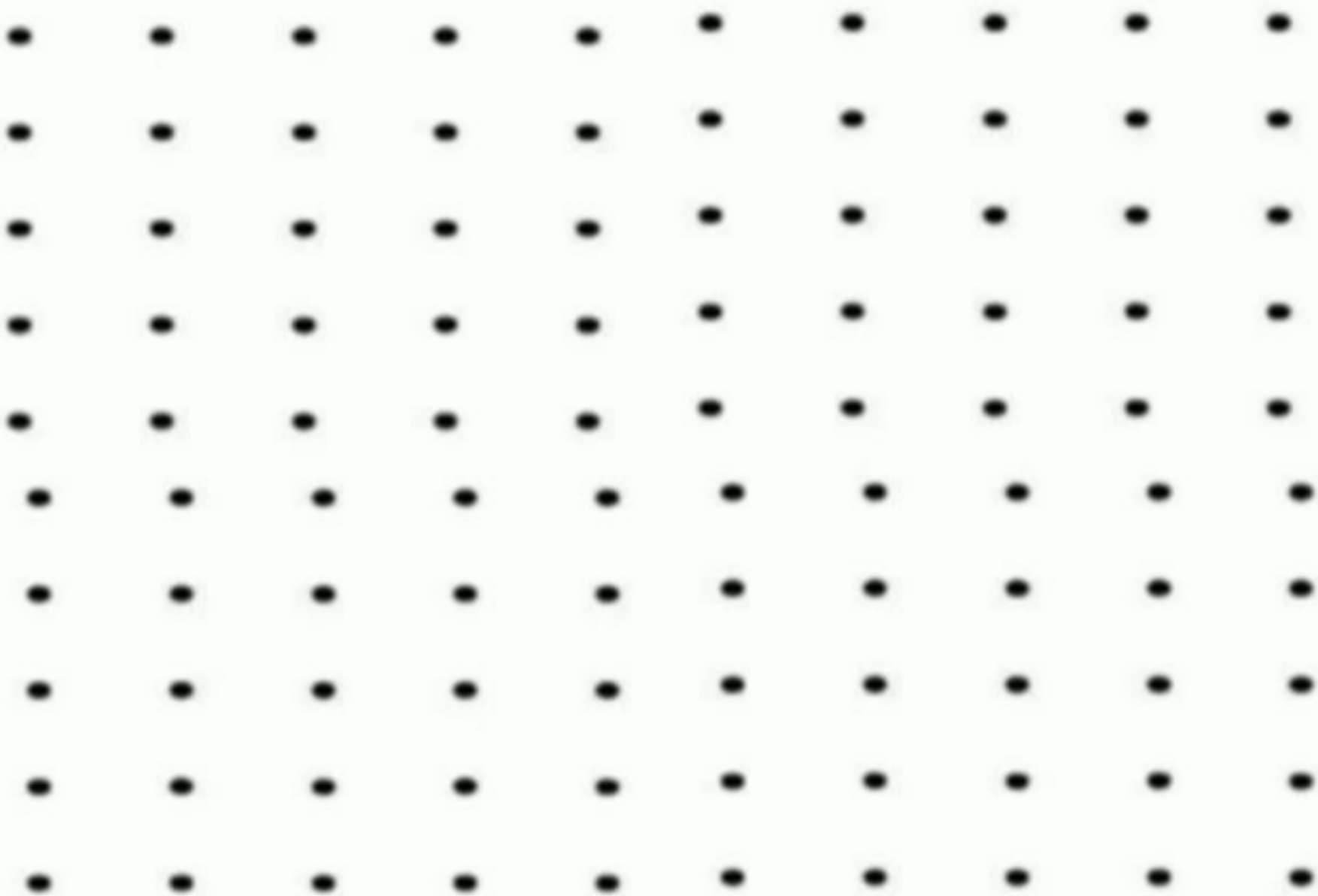

Draw any two rangoli patterns using the dot grid.

www.BANDICAM.com

4.

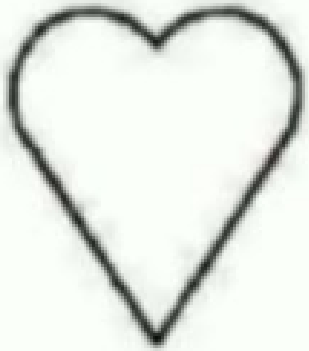

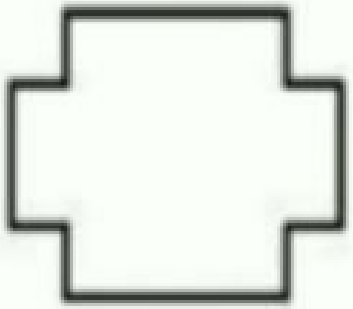

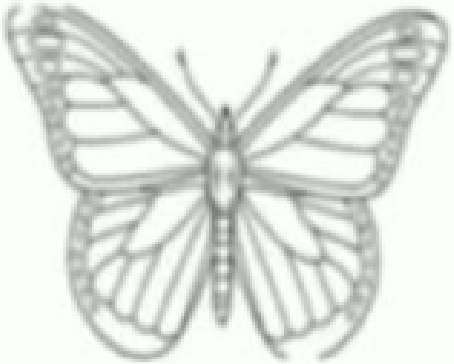

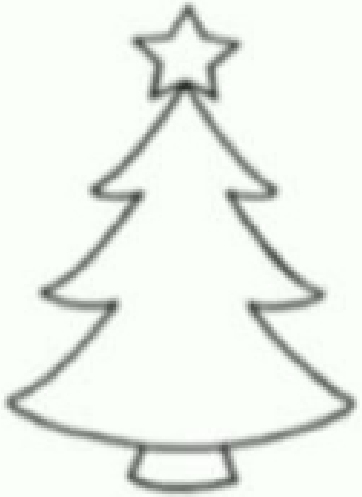

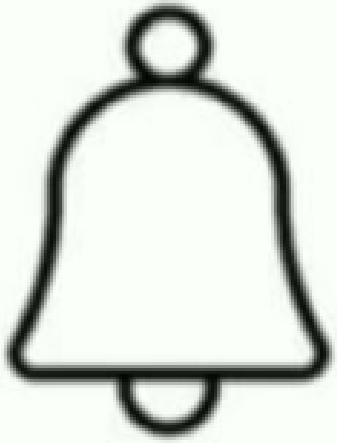

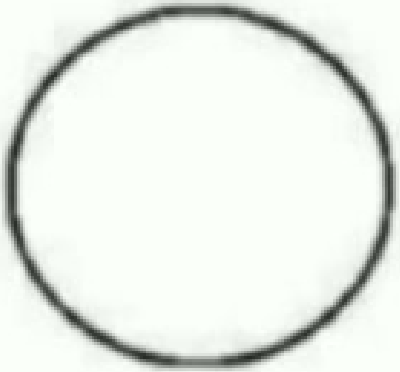

Divide the pictures into two equal halves (Mirror halves)

www.BANDICAM.com

UNDERSTANDING OF BASIC CONCEPTS

VERY SHORT ANSWER:

1. Match the same objects with different views:

a. 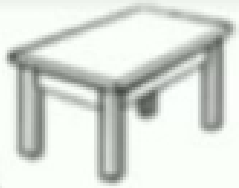 - 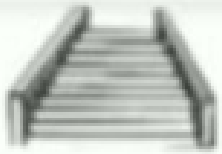

b. 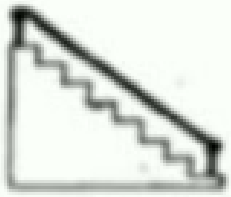 - 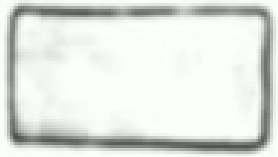

c. 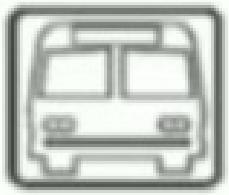 - 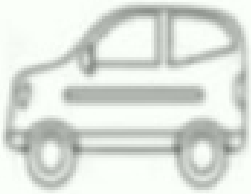

d. - 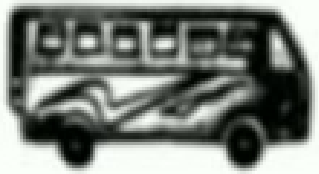

www.BANDICAM.com

2.

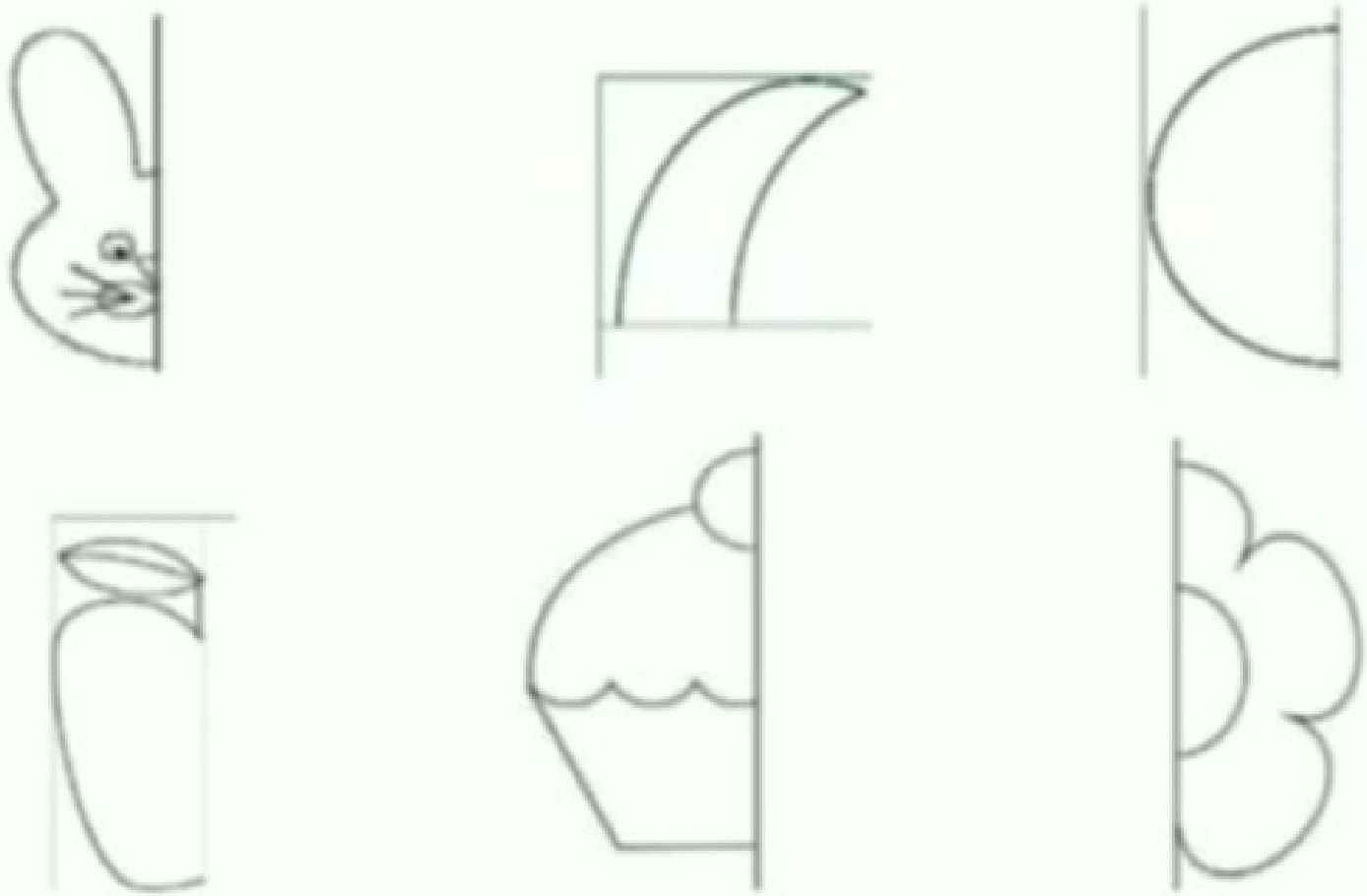

Complete the other half of the following pictures.

www.BANDICAM.com

3.

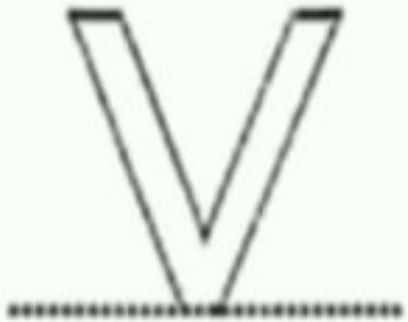

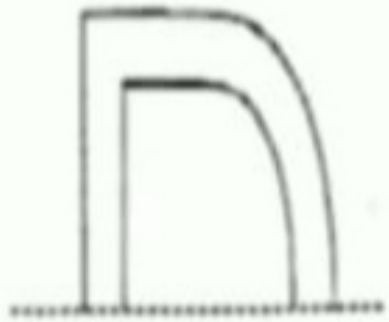

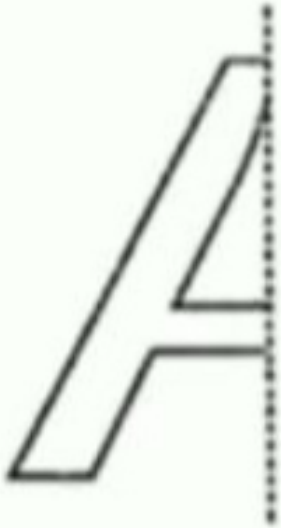

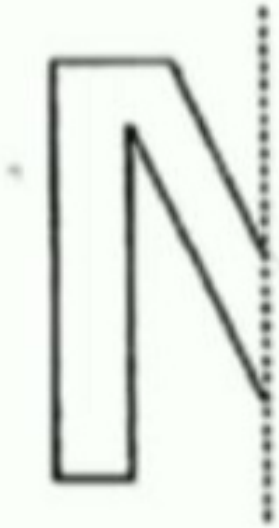

Complete the other half and find the letters of english alphabet.

www.BANDICAM.com

SHORT ANSWERS:

1.

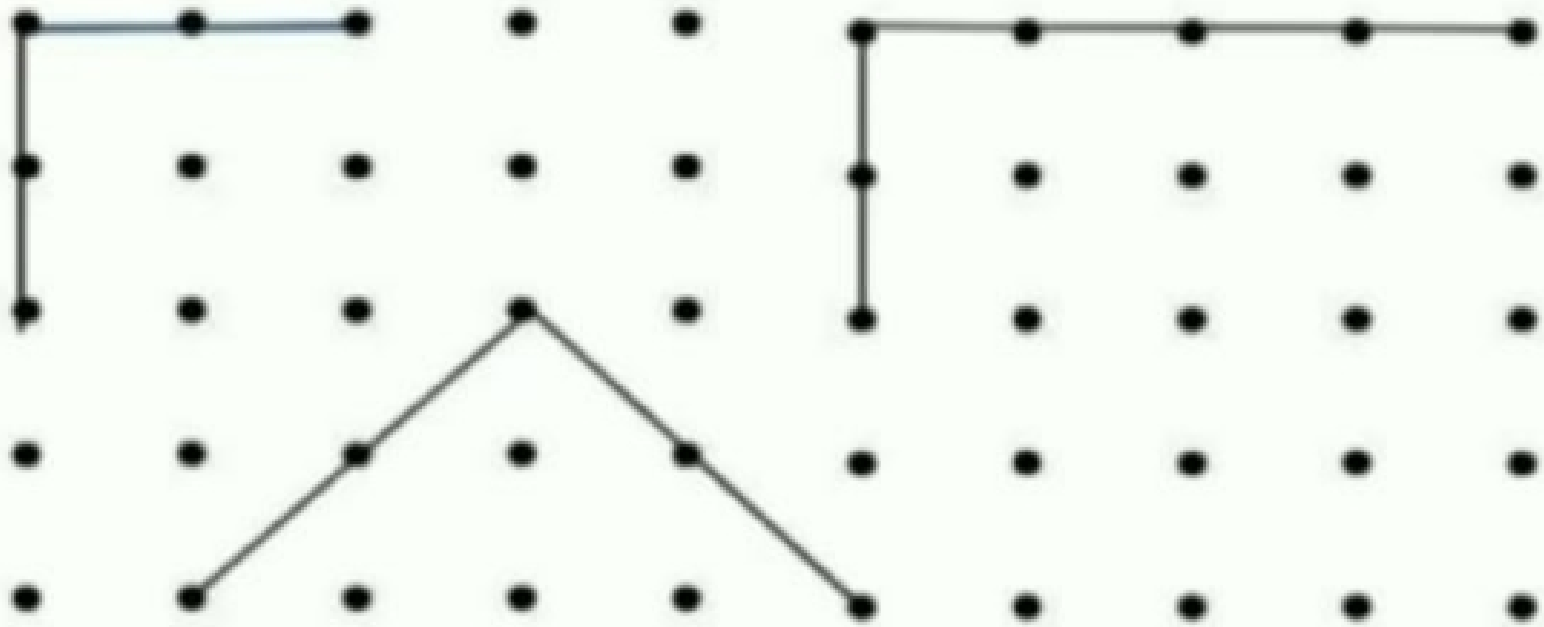

Complete the shapes by joining the dots.

www.BANDICAM.com

2. Draw the front view of the following.

a. Waterbottle b. Tree

3. Draw the top view of a pair of shoes.

4. Draw the side view of the following.

a. Bus b. House